Übung 3.1-1:

Identifikation von Gitter und Basis

Finden Sie für die nachfolgenden *Kristalle* das *Gitter* und die *Basis* (Kleine Unterschiede in den Sternen nicht beachten!).

Kristall	=	Gitter	+	Basis
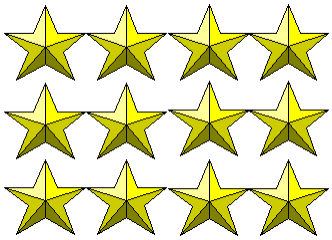	=		+	
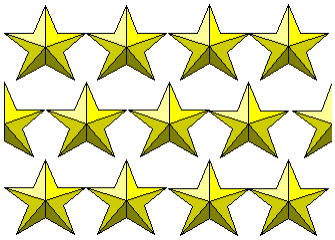	=		+	
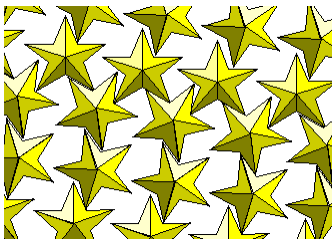	=		+	
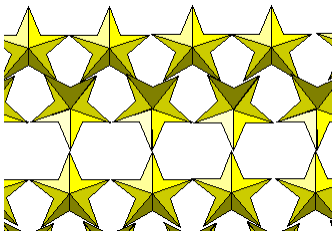	=		+	
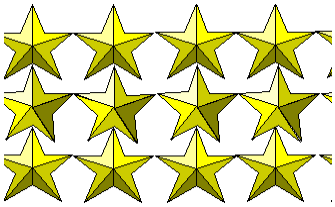	=		+	

Lösung